Step 4: Telling the Time to the Minute

© Classroom Secrets Limited 2019

Introduction

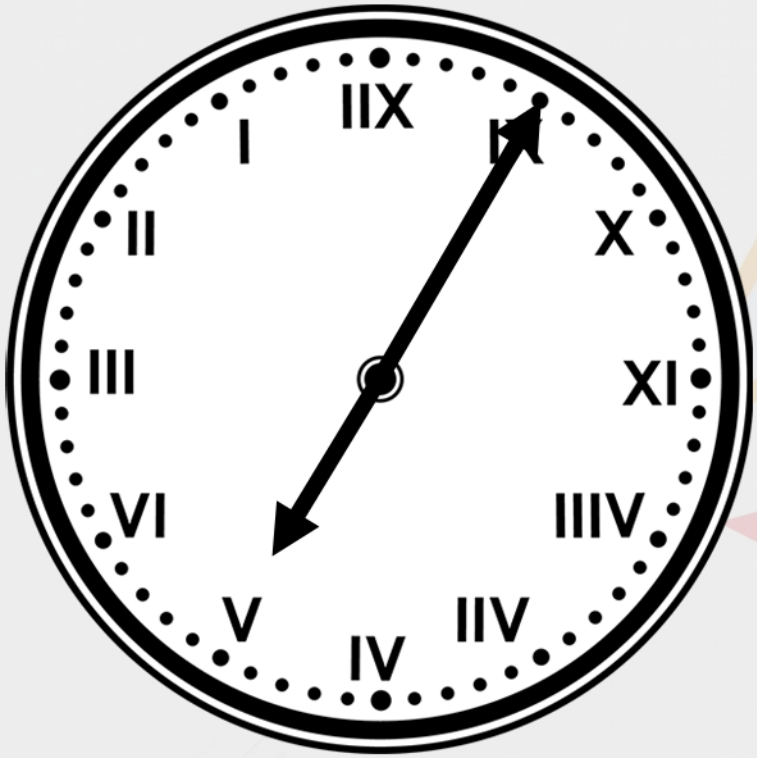

What time is shown on the clock?
HINT: Look closely at the Roman numerals...

© Classroom Secrets Limited 2019

Introduction

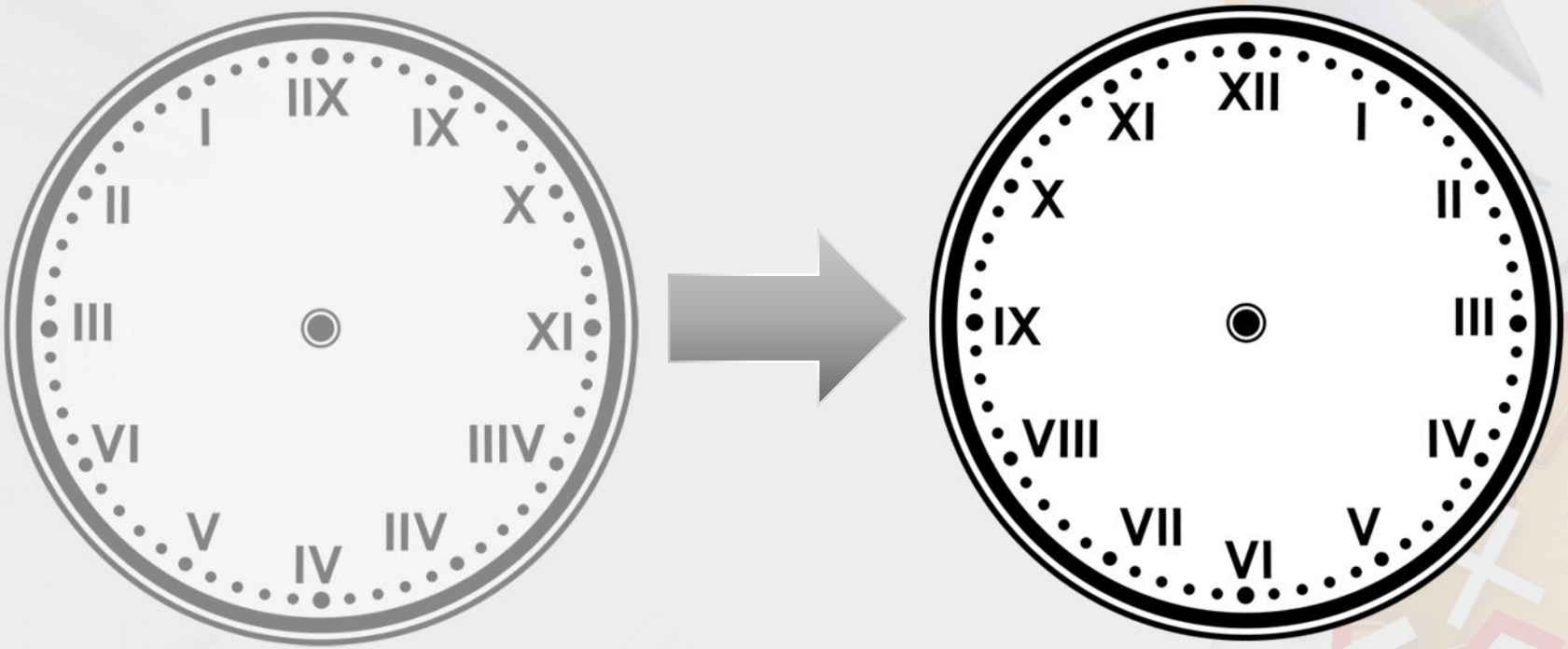

What time is shown on the clock?
HINT: Look closely at the Roman numerals...

It shows five minutes to five.
The clock face was reversed, as if it was reflected in a mirror.

© Classroom Secrets Limited 2019

Varied Fluency 1

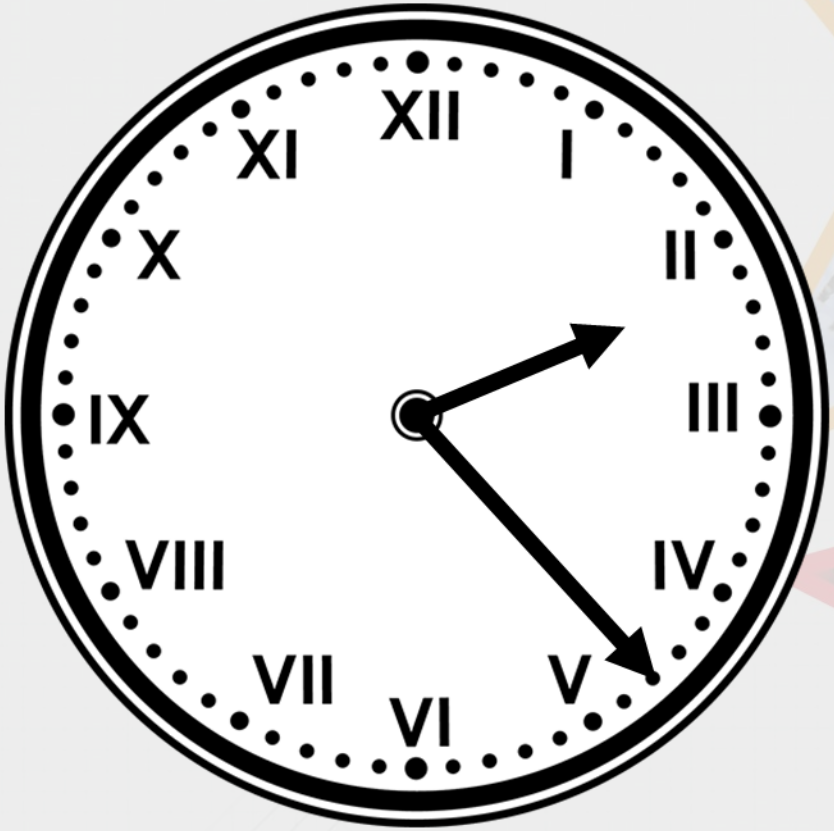

What time is shown on the clock?

Varied Fluency 1

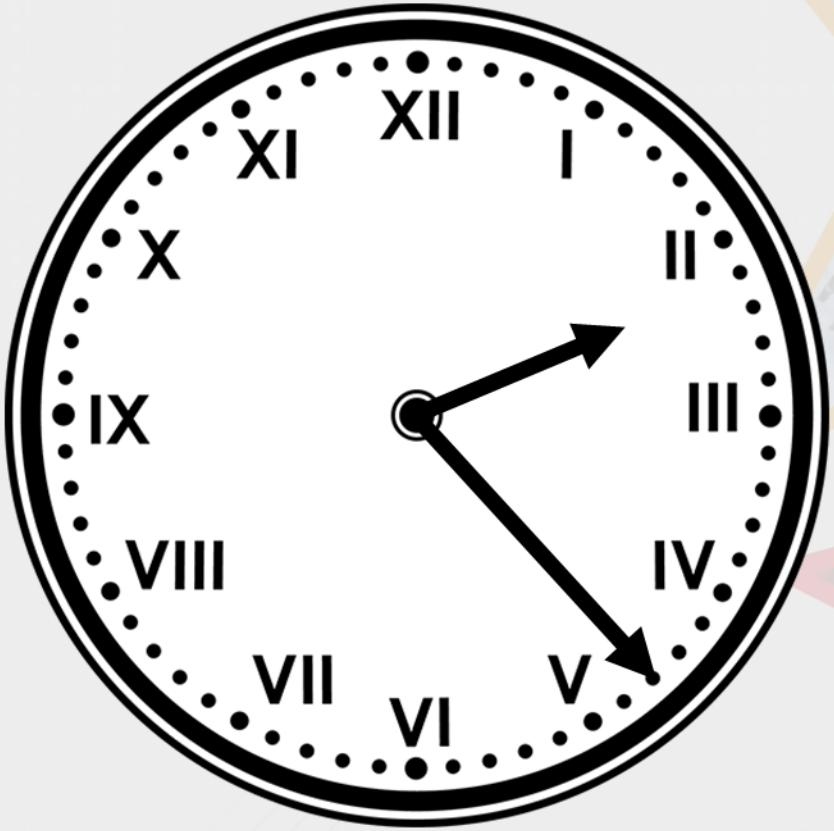

What time is shown on the clock?

Twenty-three minutes past two

© Classroom Secrets Limited 2019

Varied Fluency 2

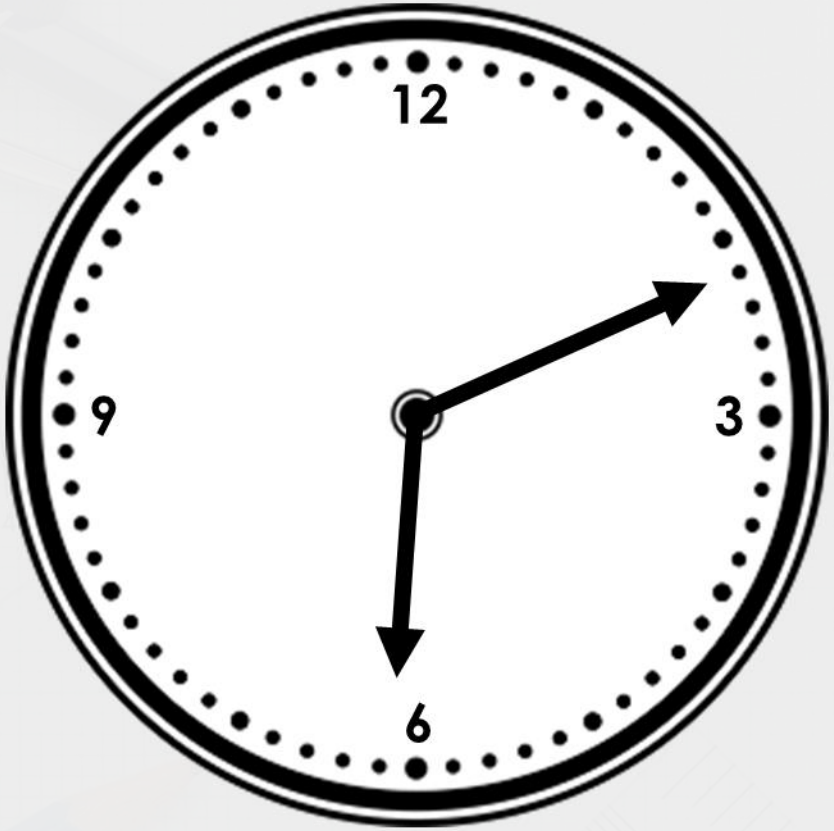

Tick the correct time shown on the clock.

- Twenty-nine minutes to 3
- Nine minutes to 6
- Eleven minutes past 6

CLASSROOM Secrets
© Classroom Secrets Limited 2019

Varied Fluency 2

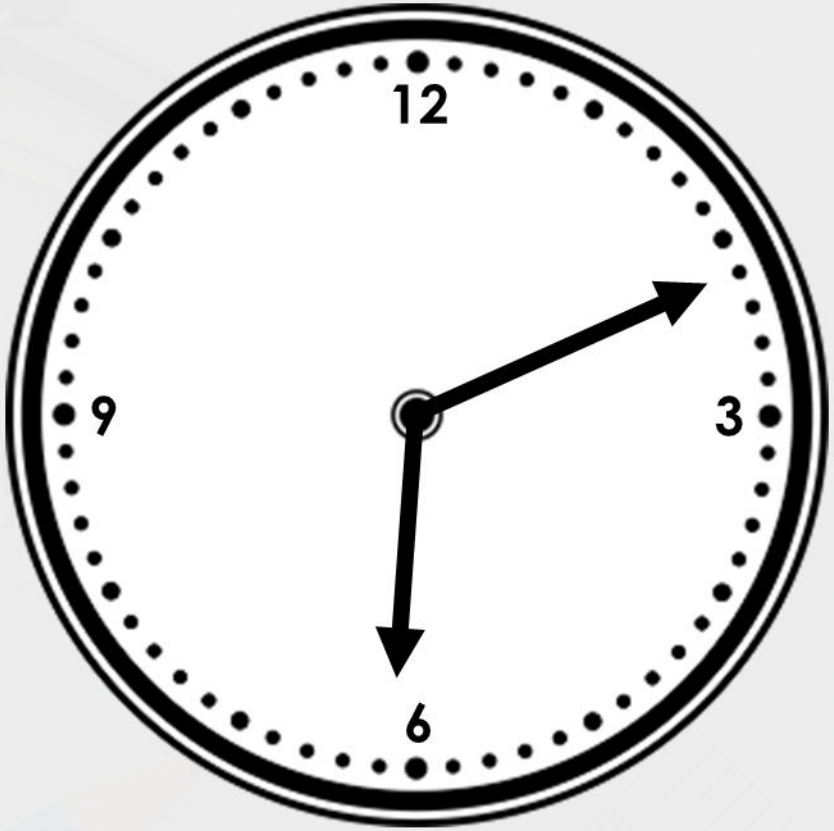

Tick the correct time shown on the clock.

Twenty-nine minutes to 3

Nine minutes to 6

✓ **Eleven minutes past 6**

© Classroom Secrets Limited 2019

Varied Fluency 3

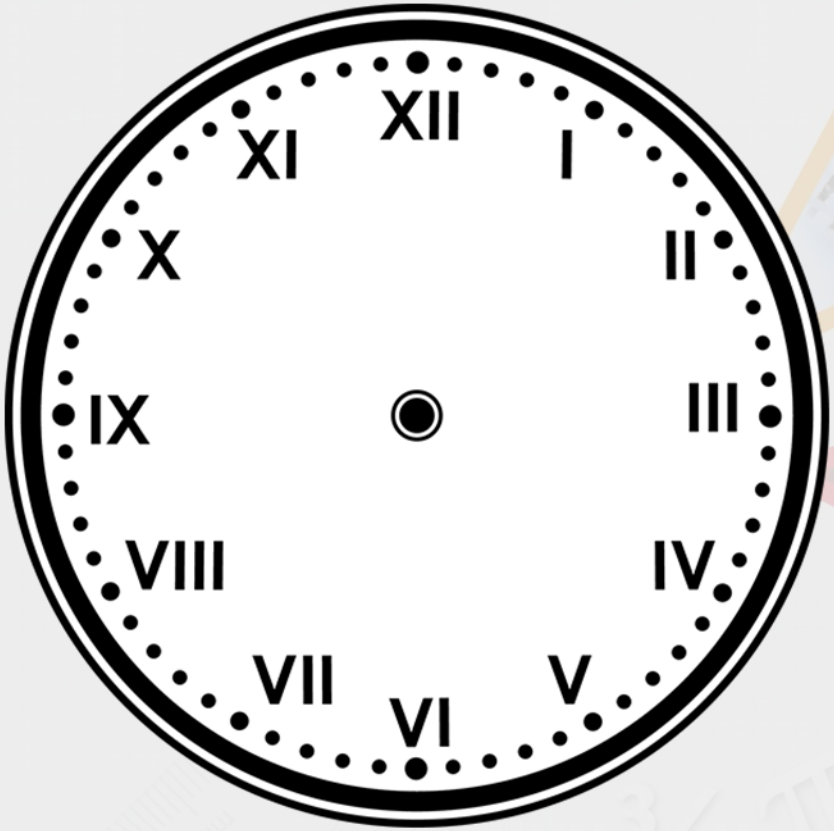

Draw hands on the clock so that it reads three minutes to one.

© Classroom Secrets Limited 2019

Varied Fluency 3

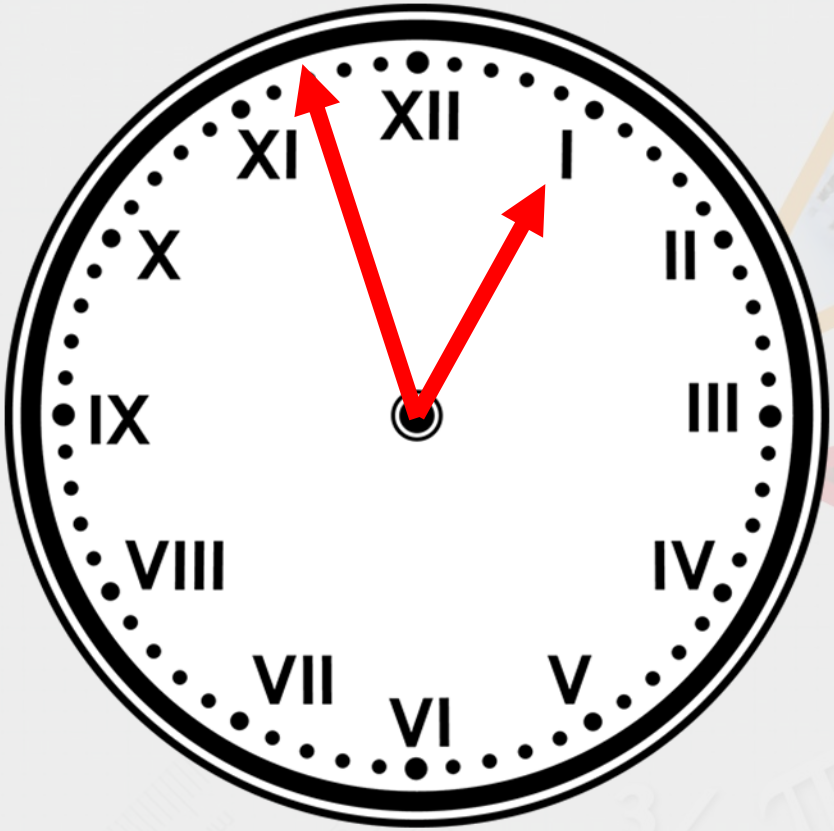

Draw hands on the clock so that it reads three minutes to one.

© Classroom Secrets Limited 2019

Varied Fluency 4

True or false?

At eleven minutes past six, the minute hand is pointing between the two and the three.

© Classroom Secrets Limited 2019

Varied Fluency 4

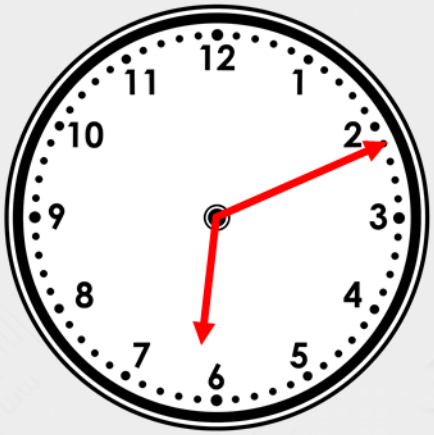

True or false?

At eleven minutes past six, the minute hand is pointing between the two and the three.

True

© Classroom Secrets Limited 2019

Problem Solving 1

Match the clocks to the correct statement.

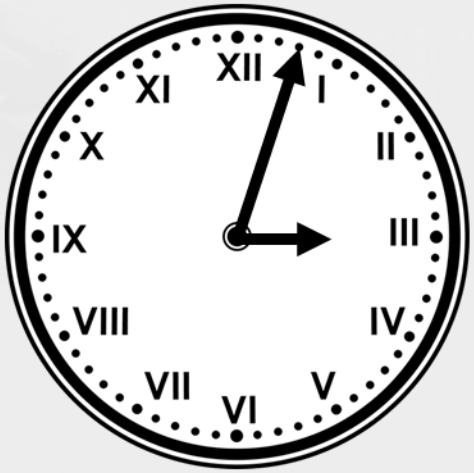

A

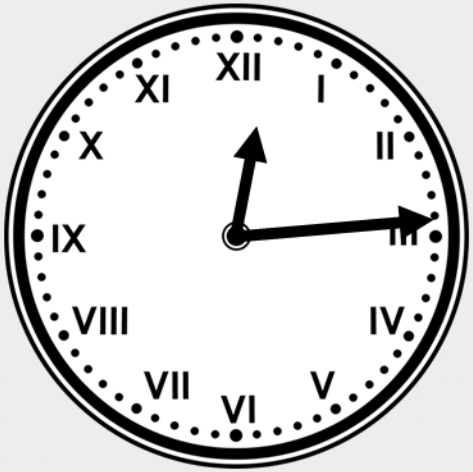

B

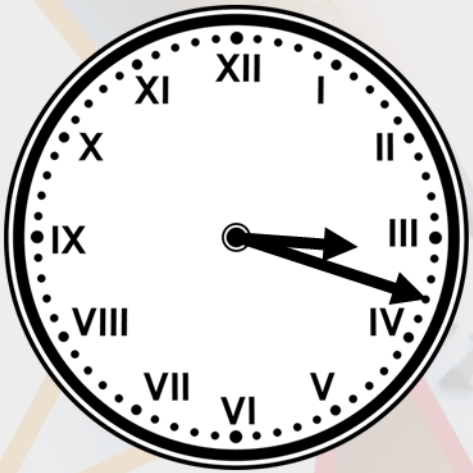

C

1. Fourteen minutes past twelve ☐

2. Three minutes past three ☐

3. Eighteen minutes past three ☐

© Classroom Secrets Limited 2019

Problem Solving 1

Match the clocks to the correct statement.

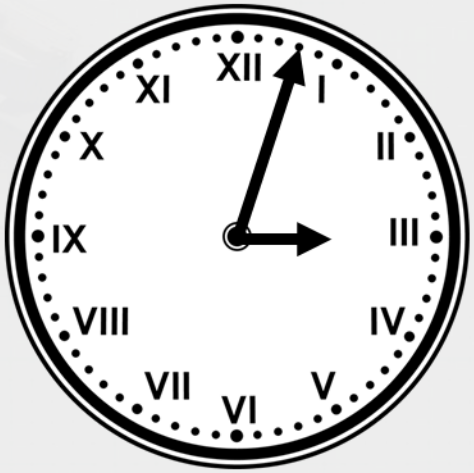

A

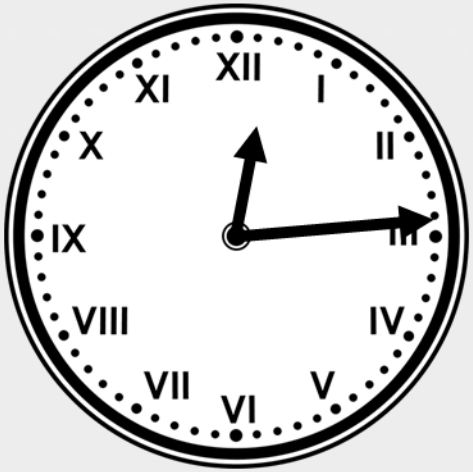

B

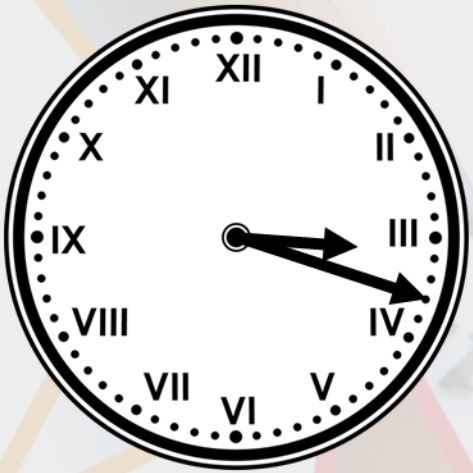

C

1. Fourteen minutes past twelve **B**

2. Three minutes past three **A**

3. Eighteen minutes past three **C**

© Classroom Secrets Limited 2019

Reasoning 1

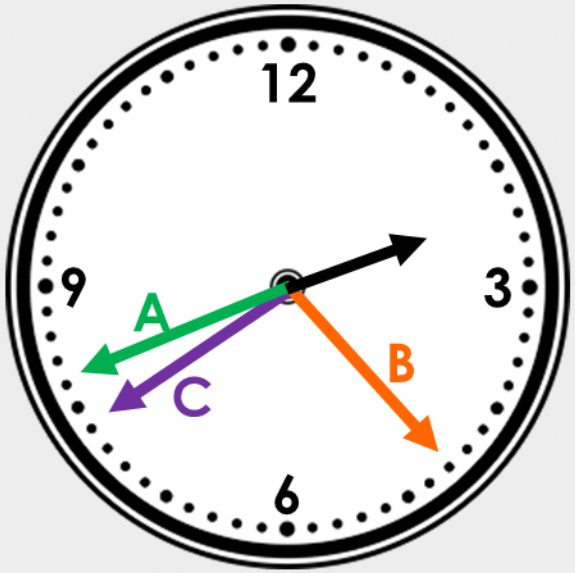

The time is twenty-one minutes to three.
Which arrow is the correct minute hand?

Explain why.

© Classroom Secrets Limited 2019

Reasoning 1

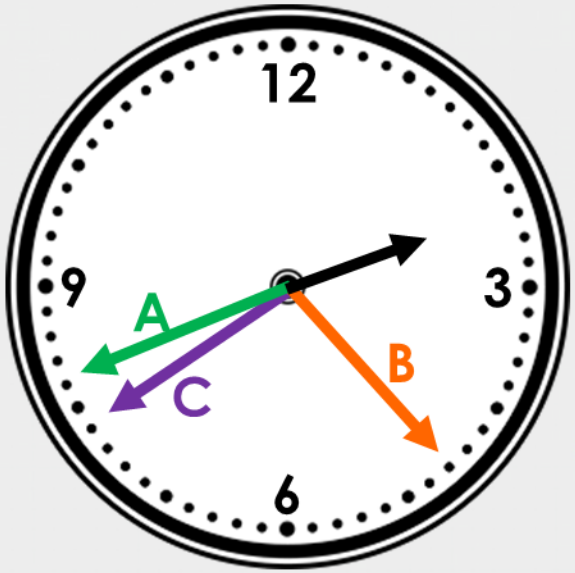

The time is twenty-one minutes to three.
Which arrow is the correct minute hand?

Explain why.

C because…

© Classroom Secrets Limited 2019

Reasoning 1

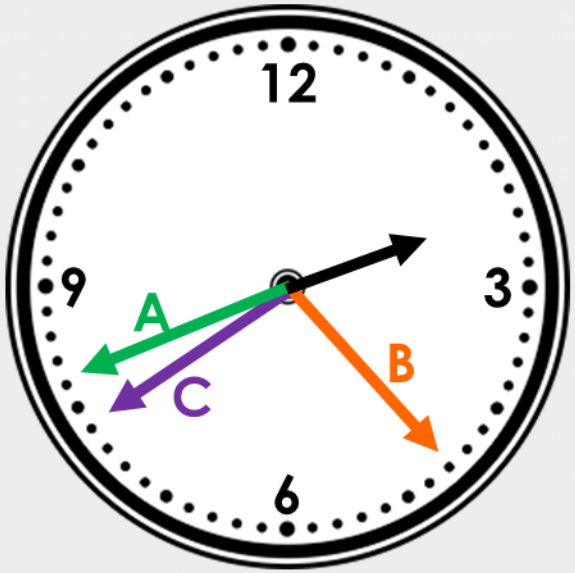

The time is twenty-one minutes to three.
Which arrow is the correct minute hand?

Explain why.

C because it is 'to' the hour so the minute hand is after the 6 and there are 21 minutes until the minute hand gets to the twelve for the next hour.

© Classroom Secrets Limited 2019

Problem Solving 2

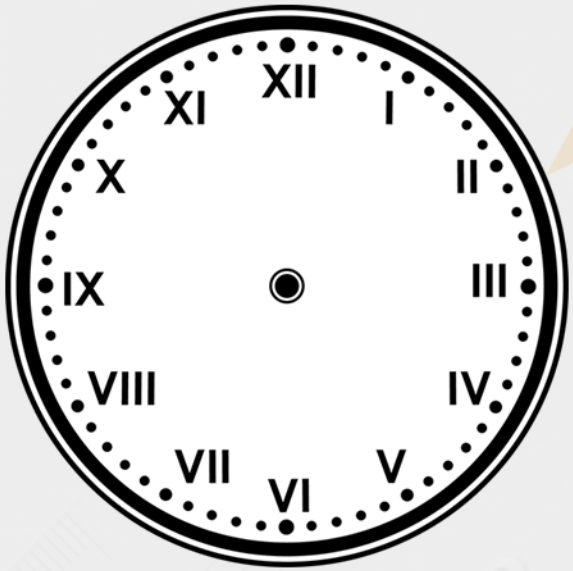

It takes Amit 36 minutes to drive to the shops.
He sets off from home at five past one.
What time does he get to the shops?

Where would the hands be on the clock
at the time he arrives at the shops?

© Classroom Secrets Limited 2019

Problem Solving 2

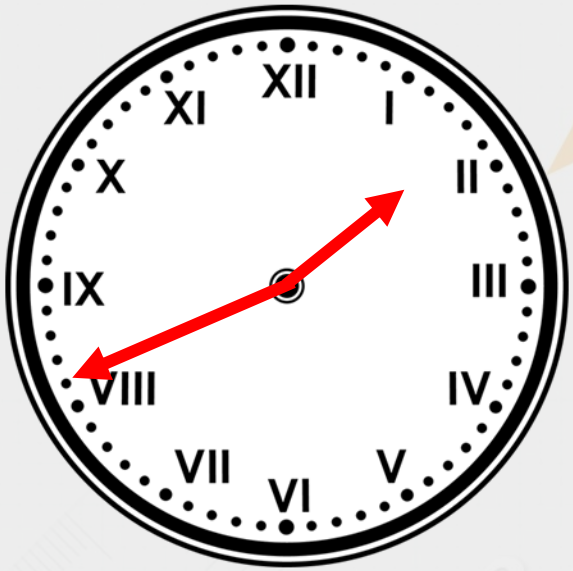

It takes Amit 36 minutes to drive to the shops.
He sets off from home at five past one.
What time does he get to the shops?

Where would the hands be on the clock at the time he arrives at the shops?

He arrives at the shops at nineteen minutes to two.

© Classroom Secrets Limited 2019