# Reasoning and Problem Solving – Mixed Problems

**1.**

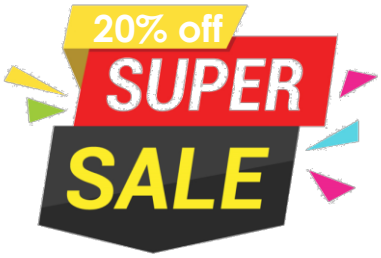

**Jardeen is an area manager. He has asked his store managers to offer discounts on pet food in their stores.**

Liverpool store

| To… | jardeen@superstore.co.uk |
|---|---|
| Subject | Discounts |

Hi Jardeen,

We're offering discounts of $\frac{1}{10}$ off all of our pet food.

Thanks,
Michelle, Store Manager, Bradford

**Woofies**
**Was: £6**
**Now: £4.50**

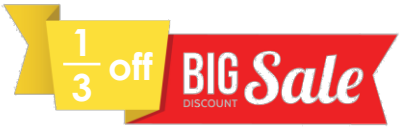

Halifax store

Manchester store

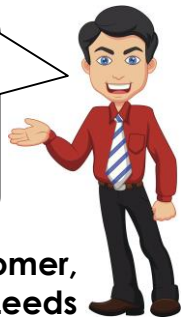

I've only paid 70% for my Woofies compared to before the discount!

Customer, Leeds

Order the stores' discounts on Woofies pet food from lowest to highest.

**2.**

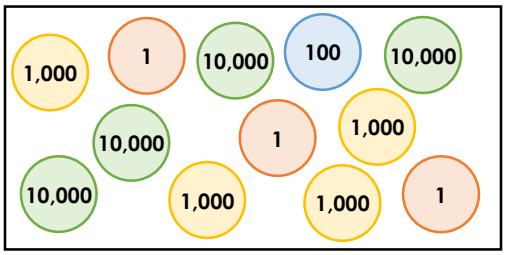

**Dennis has created this maths puzzle but has made five mistakes. Find and correct them. The arrows should not change.**

– 15,640 →

Twenty-nine thousand, four hundred and sixty-three

+ 170 →

27,633

– 1,230 →

Twenty-seven thousand, four hundred and three

+ 24,000 →

51,003

– 41,400 →

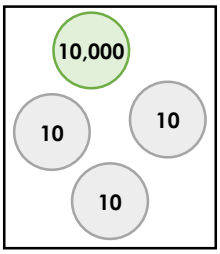


– 540 →

Nine thousand, four hundred and sixty-three

+ 50 →

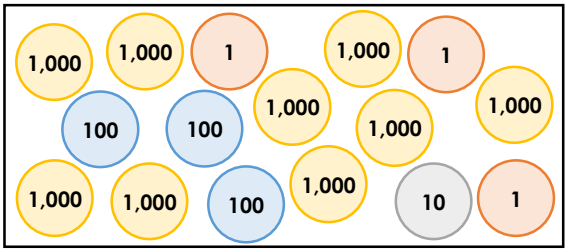


CLASSROOM Secrets
© Classroom Secrets Limited 2019

# Reasoning and Problem Solving – Mixed Problems

**3.**

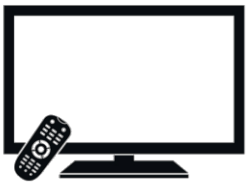

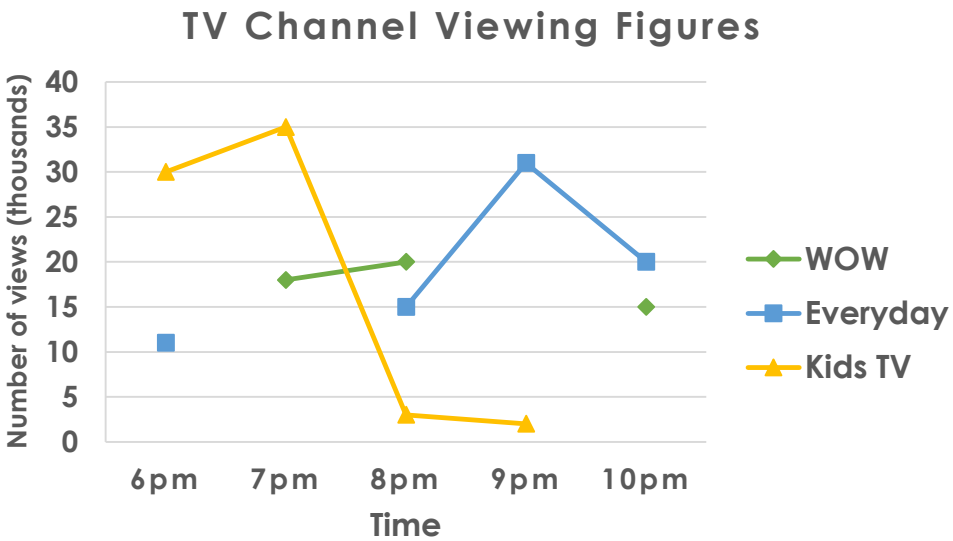

**A production company gathered information about the viewing figures of their TV channels on a Thursday evening. The table shows the total viewing figures across the three channels.**

| Time | Total viewing figures |
|---|---|
| 6pm | 56,000 |
| 7pm | 67,000 |
| 8pm | |
| 9pm | 41,000 |
| 10pm | 36,000 |

**A. Fill in the missing parts of the line graph and table.**
**B. How many fewer people were watching WOW than Everyday at 10pm?**
**C. What could have happened at 9pm?**

**4.**

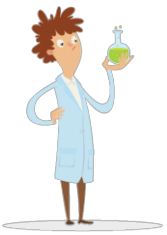

**Darlene is a scientist and has measured the mass or capacity of some objects before and after a chemical reaction.**

| Object | Mass/capacity before | Mass/capacity after |
|---|---|---|
| Wax | 600g | 1.1lbs |
| Coal | 1.5kg | 3.7lbs |
| Sulphur | 0.5lbs | 250g |
| Water | 2.6 pints | 1.5L |
| Nitric acid | 150ml | $\frac{1}{4}$ pint |

**Sort the objects into those which gained mass and those which lost mass/capacity.**
**Use 1 pint ≈ 568ml and 1kg = 2.2lbs.**

| Gained mass/capacity | Lost mass/ capacity |
|---|---|
| | |

© Classroom Secrets Limited 2019

# Reasoning and Problem Solving – Mixed Problems

**5.**

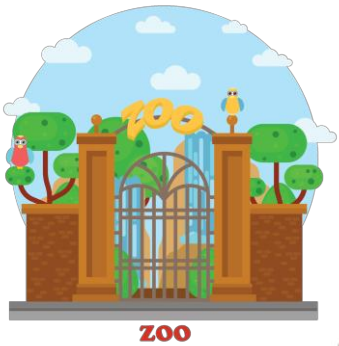

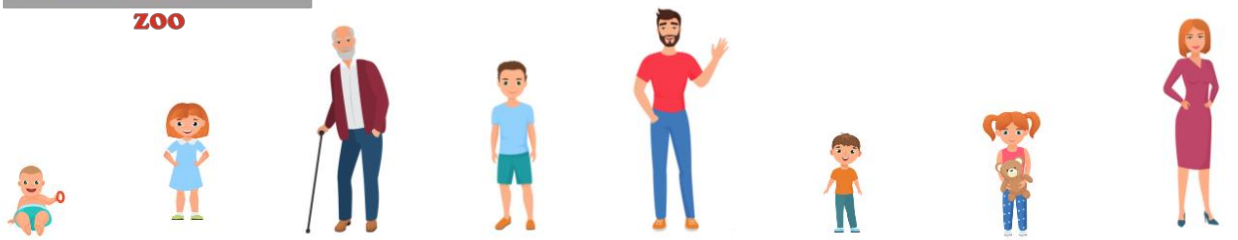

**Julie wants to go to the zoo with her family for her 7th birthday. The prices depend on their ages.**

| Ticket type | Price |
|---|---|
| Adult | £24.99 |
| Junior (6-12 years) | £18.49 |
| Infant (1-5 years) | £11.99 |
| OAP (65 years +) | £22 |
| Baby (< 12 months) | Free |

| Freddie | Polly | Jim | Henry | Jack | Archie | Sarah | Barb |
|---|---|---|---|---|---|---|---|
| 28 weeks | 71 months | 73 years | 11 years 5 months | 36 years | 27 months | 86 months | 38 years |

**Julie's mum, Barb, buys five of the tickets and spends £83.97. Whose tickets could she have bought?**

**6.**

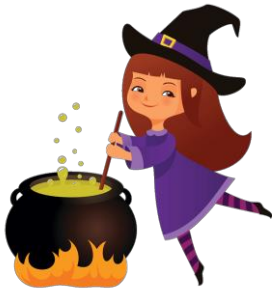

**Wilma the witch orders ingredients to make potions.**

| | Ingredient | | | |
|---|---|---|---|---|
| Number of packs bought | Beetle wings (pack of 6) | Bee wings (pack of 8) | Snot (one 10ml bottle) | Frog legs (pack of 9) |
| 1-11 | £2 | £2.30 | £18 | £38 |
| 12-23 | £1.50 | £1.90 | £15.70 | £35 |
| 24 or more | £1 | £1.25 | £12.30 | £32 |

**A. She needs 1,153 beetle wings, 185 frog legs and 106ml of snot for a potion. What is the least expensive way to buy the ingredients? Explain your answer.**

**B. She currently buys 9 packs of bees wings every month for a ritual. She thinks she could save over £50 a year if she bought the same number of beetle wings each month instead. Is she correct? Explain your answer.**

© Classroom Secrets Limited 2019

# Reasoning and Problem Solving – Mixed Problems

**1.**

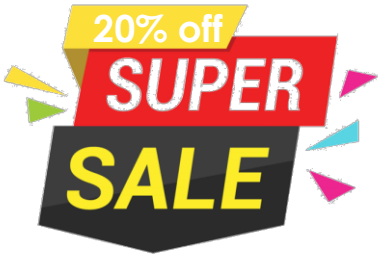

**Jardeen is an area manager. He has asked his store managers to offer discounts on pet food in their stores.**

Liverpool store

| To… | jardeen@superstore.co.uk |
|---|---|
| Subject | Discounts |

Hi Jardeen,

We're offering discounts of $\frac{1}{10}$ off all of our pet food.

Thanks,
Michelle, Store Manager, Bradford

**Woofies**
**Was: £6**
**Now: £4.50**

Halifax store

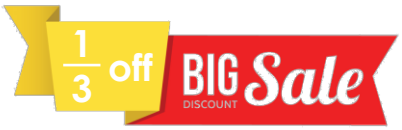


Manchester store

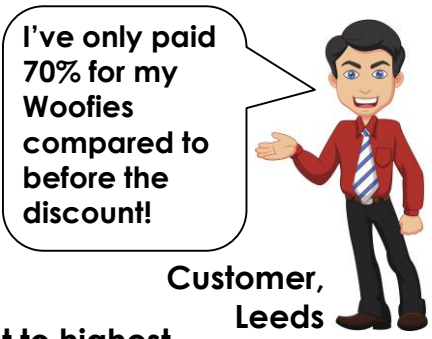


Customer, Leeds

Order the stores' discounts on Woofies pet food from lowest to highest.

Bradford (10%), Liverpool (20%) Halifax (25%) Leeds (30%), Manchester (33.3%)

**2.**

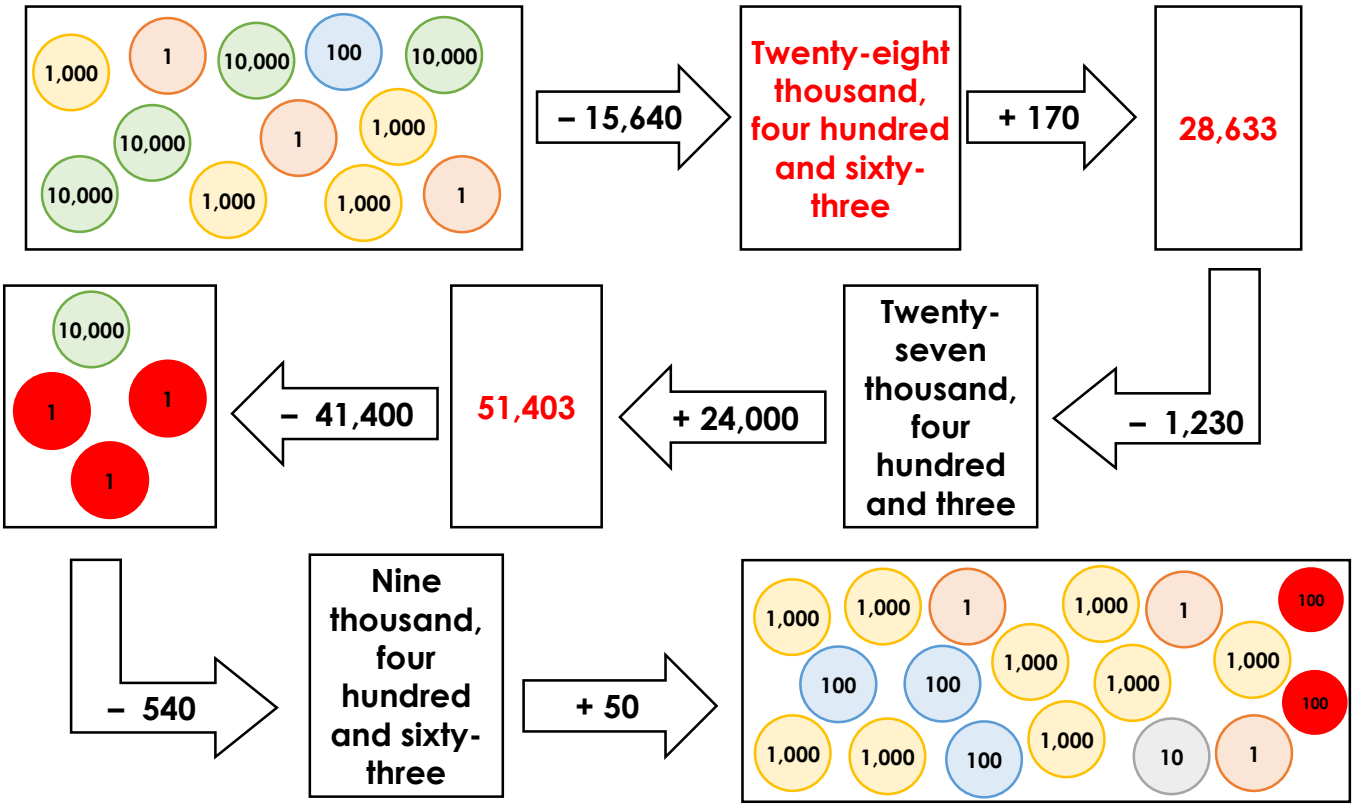

**Dennis has created this maths puzzle but has made five mistakes. Find and correct them. The arrows should not change.**

© Classroom Secrets Limited 2019

# Reasoning and Problem Solving – Mixed Problems

**3.**

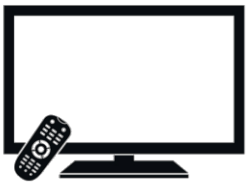

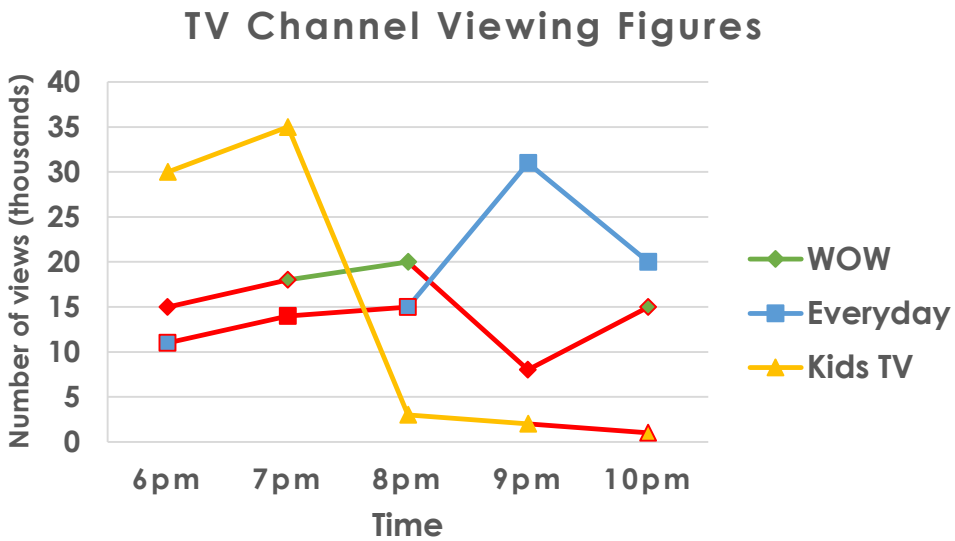

**A production company gathered information about the viewing figures of their TV channels on a Thursday evening. The table shows the total viewing figures across the three channels.**

| Time | Total viewing figures |
|---|---|
| 6pm | 56,000 |
| 7pm | 67,000 |
| 8pm | 38,000 |
| 9pm | 41,000 |
| 10pm | 36,000 |

**A. Fill in the missing parts of the line graph and table.**
**B. How many fewer people were watching WOW than Everyday at 10pm?** 5,000
**C. What could have happened at 9pm?**

Most people that were watching WOW started watching Everyday.

**4.**

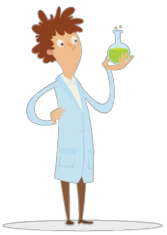

**Darlene is a scientist and has measured the mass or capacity of some objects before and after a chemical reaction.**

| Object | Mass/capacity before | Mass/capacity after |
|---|---|---|
| Wax | 600g | 1.1lbs |
| Coal | 1.5kg | 3.7lbs |
| Sulphur | 0.5lbs | 250g |
| Water | 2.6 pints | 1.5L |
| Nitric acid | 150ml | $\frac{1}{4}$ pint |

**Sort the objects into those which gained mass and those which lost mass/capacity.**
**Use 1 pint ≈ 568ml and 1kg = 2.2lbs.**

| Gained mass/capacity | Lost mass/ capacity |
|---|---|
| Wax, Nitric acid | Coal, Sulphur, Water |

© Classroom Secrets Limited 2019

# Reasoning and Problem Solving – Mixed Problems

**5.**

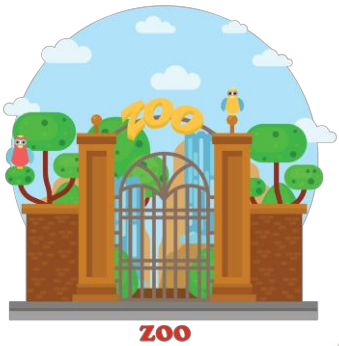

**Julie wants to go to the zoo with her family for her 7th birthday. The prices depend on their ages.**

| Ticket type | Price |
|---|---|
| Adult | £24.99 |
| Junior (6-12 years) | £18.49 |
| Infant (1-5 years) | £11.99 |
| OAP (65 years +) | £22 |
| Baby (< 12 months) | Free |

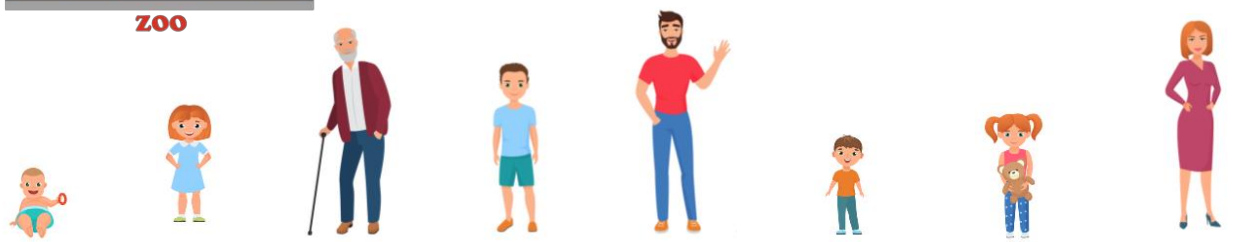

| Freddie | Polly | Jim | Henry | Jack | Archie | Sarah | Barb |
|---|---|---|---|---|---|---|---|
| 28 weeks | 71 months | 73 years | 11 years 5 months | 36 years | 27 months | 86 months | 38 years |

**Julie's mum, Barb, buys five of the tickets and spends £83.97. Whose tickets could she have bought?** Various possible answers, for example:

Her own, Julies, Jim's, Henry's and Freddie's.

**6.**

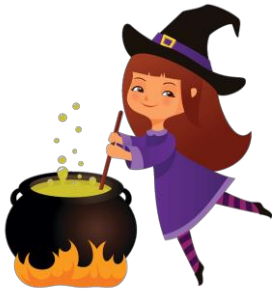

**Wilma the witch orders ingredients to make potions.**

| | Ingredient | | | |
|---|---|---|---|---|
| Number of packs bought | Beetle wings (pack of 6) | Bee wings (pack of 8) | Snot (one 10ml bottle) | Frog legs (pack of 9) |
| 1-11 | £2 | £2.30 | £18 | £38 |
| 12-23 | £1.50 | £1.90 | £15.70 | £35 |
| 24 or more | £1 | £1.25 | £12.30 | £32 |

**A. She needs 1,153 beetle wings, 185 frog legs and 106ml of snot for a potion. What is the least expensive way to buy the ingredients? Explain your answer.**

She should buy 193 packs of beetle wings for £193, 21 packs of frog legs for £735 and 11 bottles of snot for £198, totalling £1,126.

**B. She currently buys 9 packs of bees wings every month for a ritual. She thinks she could save over £50 a year if she bought the same number of beetle wings each month instead. Is she correct? Explain your answer.**

No because she will only save £32.40 as she would spend £20.70 per month on bees wings and £18 a month on beetle wings.

© Classroom Secrets Limited 2019